Ecris les fractions correspondant aux figures.

http://www.toupty.com

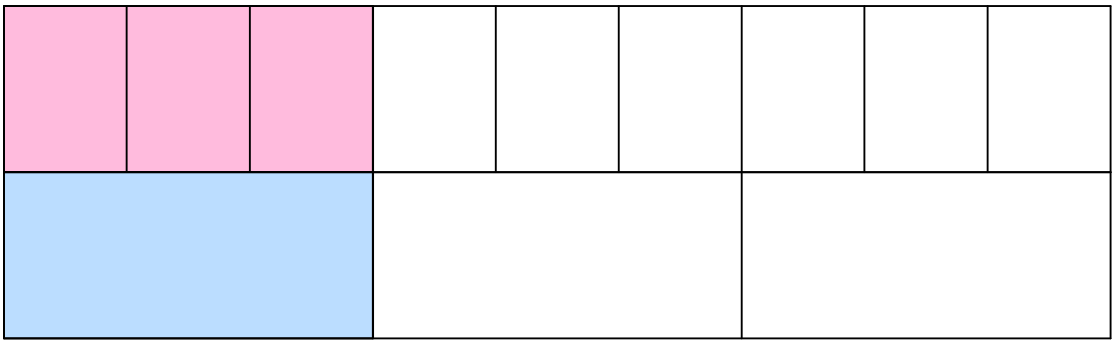

$\frac{\quad}{9}$

$\frac{\quad}{3}$

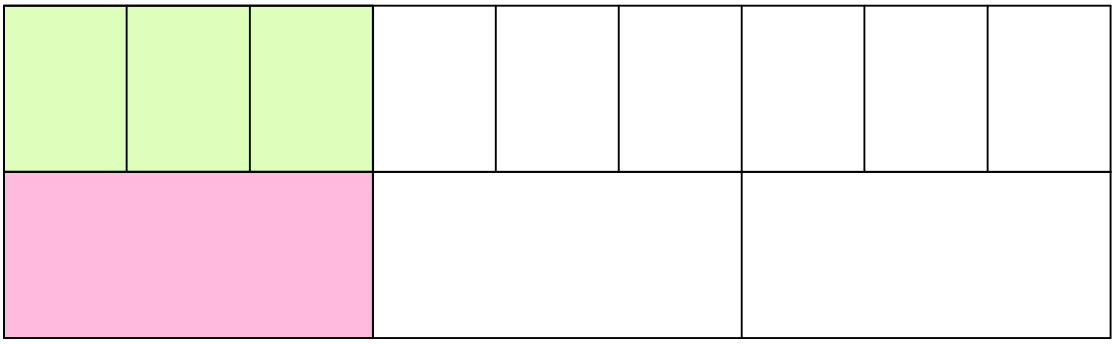

$\frac{\quad}{9}$

$\frac{\quad}{3}$

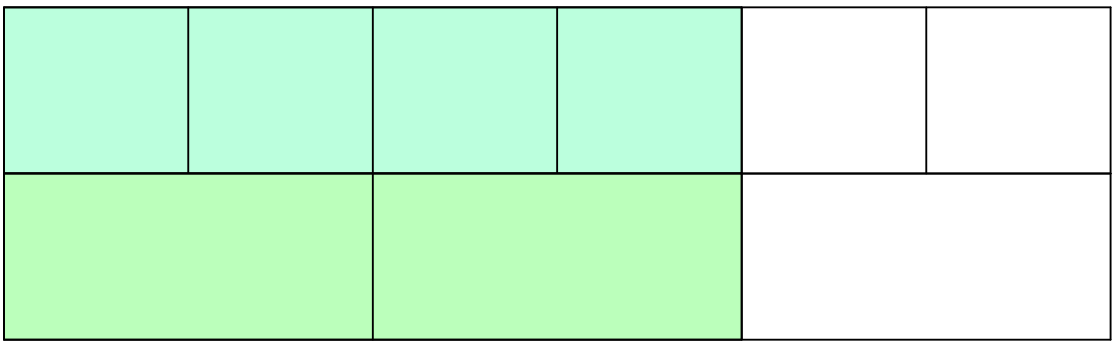

$\frac{\quad}{6}$

$\frac{\quad}{3}$

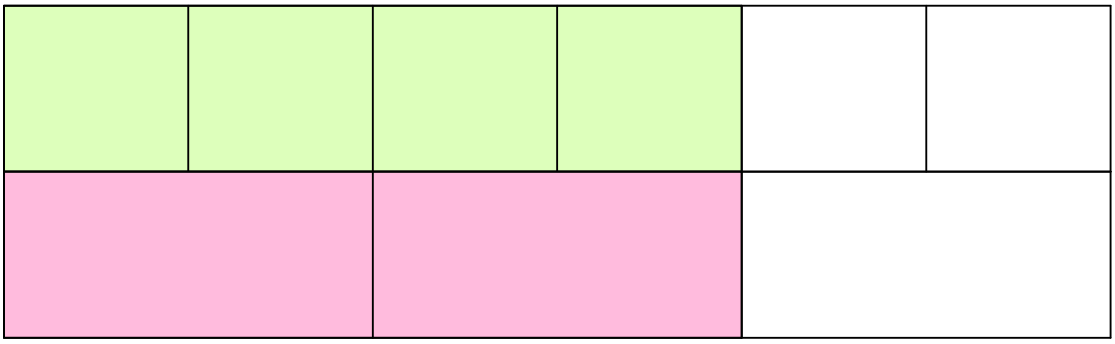

$\frac{\quad}{6}$

$\frac{\quad}{3}$